NAME _____ DATE _____

CAMPARING THE NUMBERS

Count the objects and fill in the number bond and place value chart. Complete the sentences to add the tens and ones.

1) 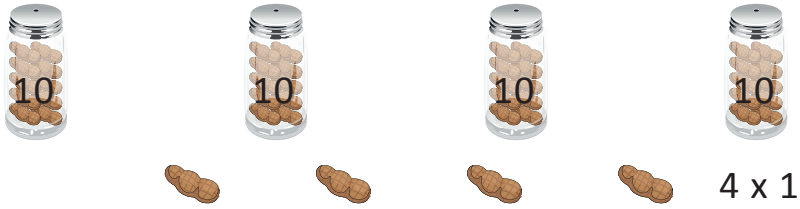

4 x 10 = 40

4 x 1 = 4

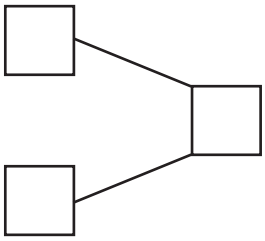

40 + 4 = ____.

How much 44 is more than 40 ? Ans: ____.

---

2) 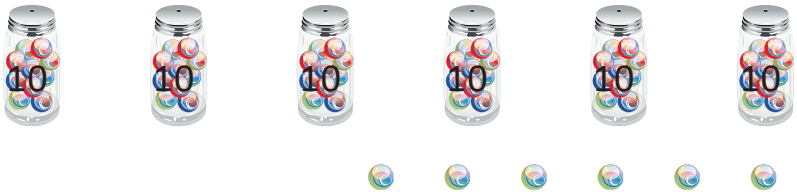

6 x 10 = 60

6 x 1 = 6

Tens	Ones

60 + 6 = ____.

How much 66 is more than 60 ? Ans: ____.

---

3) 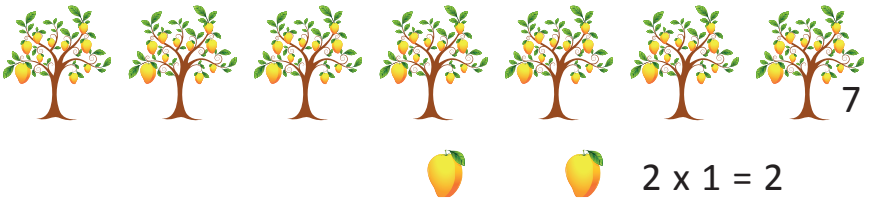

7 x 10 = 70

2 x 1 = 2

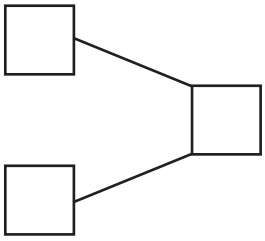

70 + 2 = ____.

How much 72 is more than 70 ? Ans: ____.

---

4) 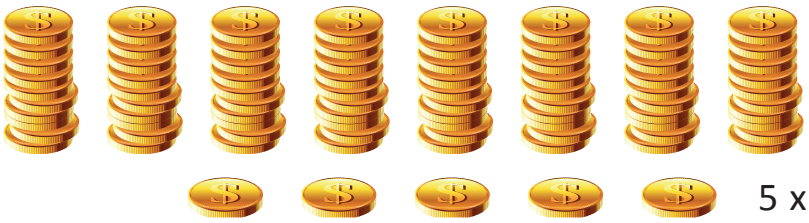

8 x 10 = 80

5 x 1 = 5

Tens	Ones

80 + 5 = ____.

How much 85 is more than 80 ? Ans: ____.

edubuzzkids.com © 2013. All Rights Reserved.